Name: _____

THANKSGIVING

DAY 1

Daily Math Morning Work

Fill in the missing number.

1 2 ☐ 4 ☐ 6 7 ☐ 9 ☐

Find the sum.

4 + 6= _____

3 + 7= _____

5 + 2= _____

Find the difference.

6 - 2 = _____

8 - 1 = _____

6 - 5= _____

Count the tens and ones.

☐ + ☐

total ☐

☐ + ☐

total ☐

Greater than or less than. Write < or >.

29 ☐ 30

16 ☐ 12

Fill in the missing numbers.

one less		one more
	10	

one less		one more
	25	

one less		one more
	13	

one less		one more
	20	

one less		one more
	8	

one less		one more
	28	

Name: _____

THANKSGIVING

DAY 2

Daily Math Morning Work

Fill in the missing number.

11 ☐ 13 ☐ 15 16 ☐ 18 19 ☐

Draw the image that comes next.

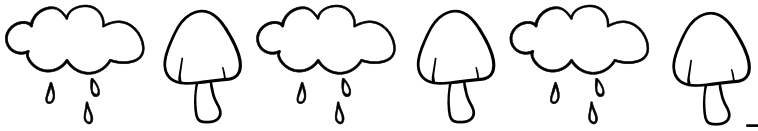

_____

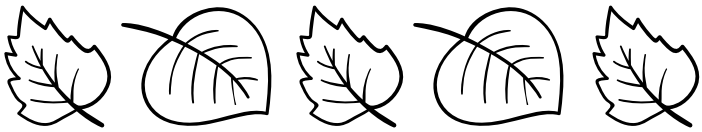

_____

Count by 10 - 100.

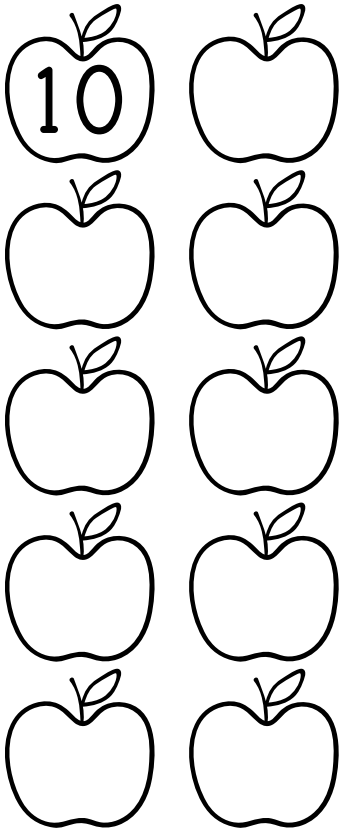

Fill in the times shown on the clock.

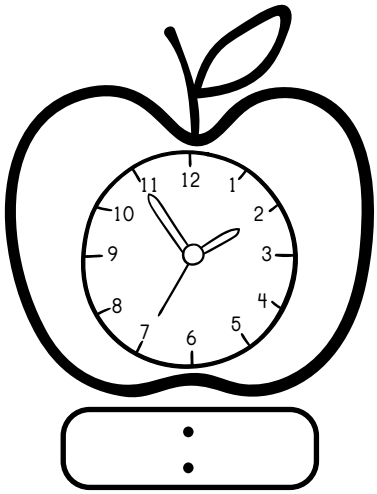

:

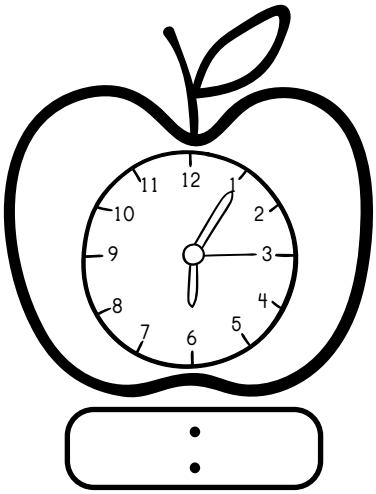

:

Color the pie that has a triangle topping.

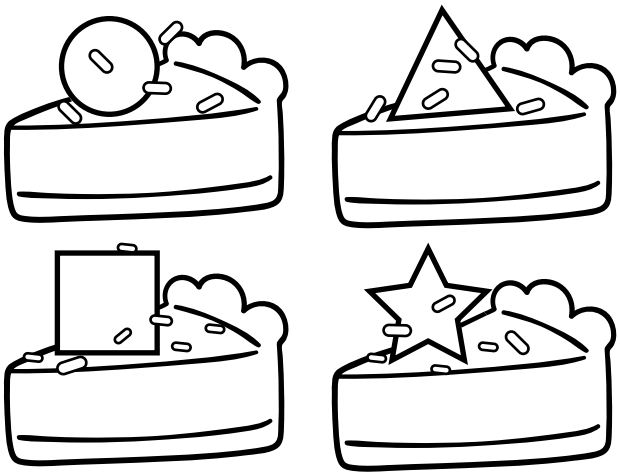

Draw a spot on each mushroom's head to match the number.

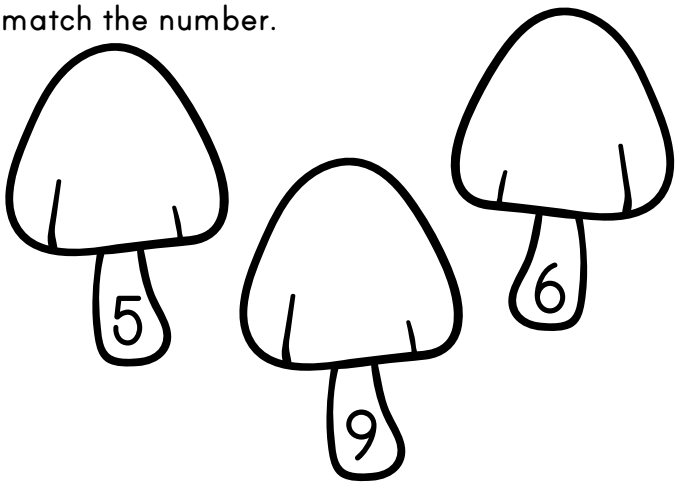

Name: _____

THANKSGIVING

DAY 3

Daily Math Morning Work

Fill in the missing number.

21 ☐ 23 ☐ 15 ☐ 27 ☐ 29 ☐

Write the number sentence and solve the problem.

Susan has three apples. Anna gives Susan two more apples. How many apples does Susan have in all?

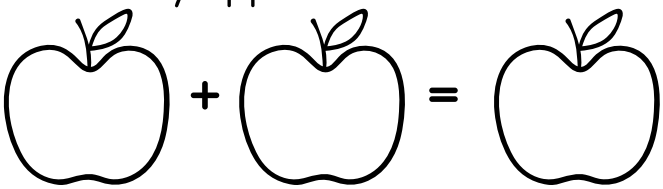

Find the sum.

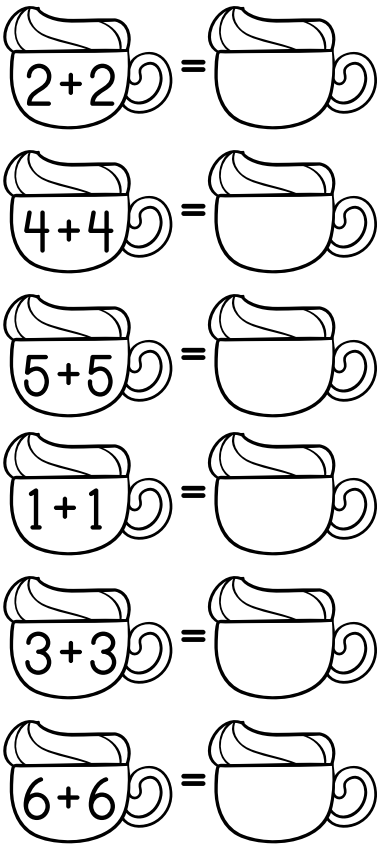

Measure each image below. Write the number of the units and color the taller pumpkin.

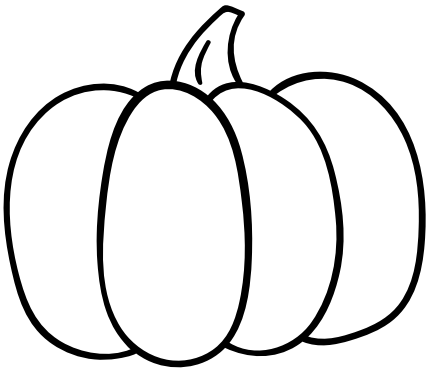

5
4
3
2
1

_____ units

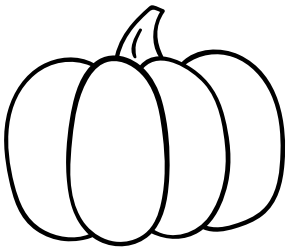

5
4
3
2
1

_____ units

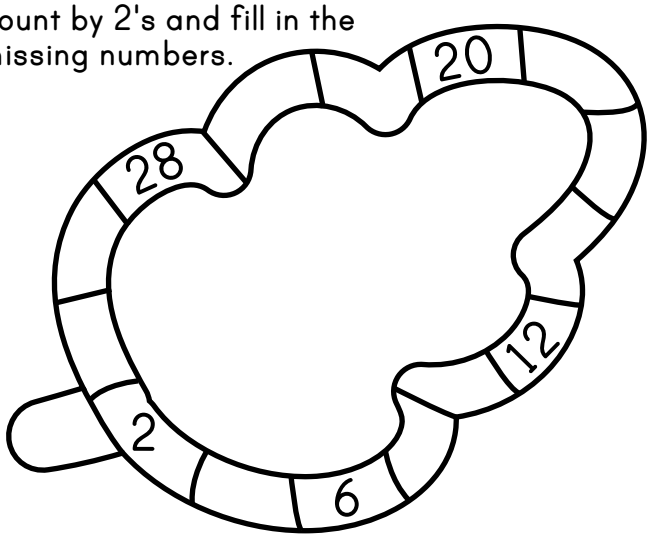

Count by 2's and fill in the missing numbers.

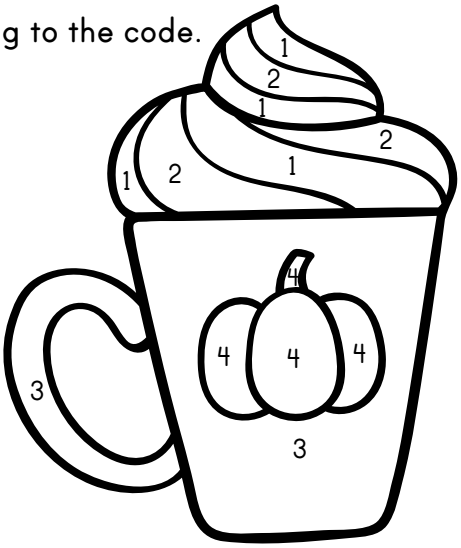

Color according to the code.

1- orange
2- peach
3- yellow
4- red

Name: _____

THANKSGIVING

DAY 4

Daily Math Morning Work

Greater than or less than. Write < , > or =.

22 29	20 11	18 18

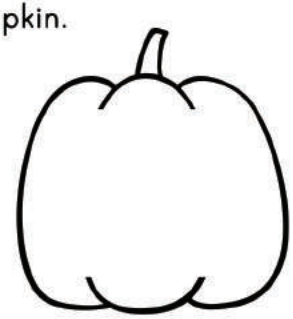

Write the correct number in the pumpkin.

I am higher than 17.
I am lower than 19.
I am an even number.
What number am I?

Write the number of sides for each shape.

Shapes	Number of sides

Color to make an AB pattern.

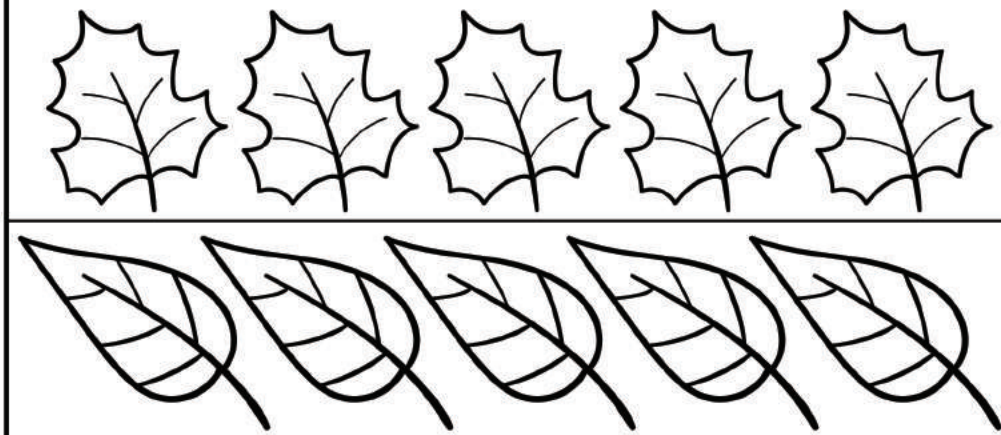

Draw the tally marks to match the number.

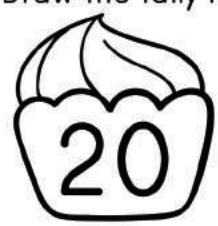

Count the tally marks and write the number.

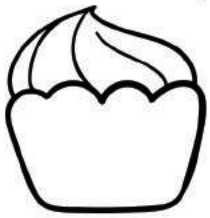

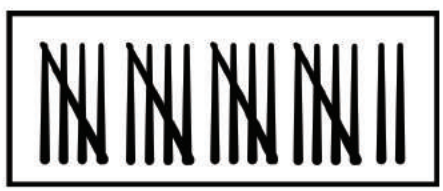

Color according to the code.

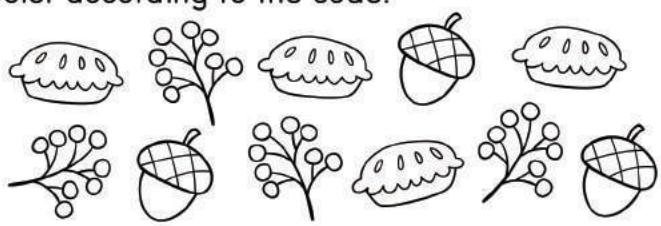

	1	2	3	4	5

Name: _____

THANKSGIVING

DAY 5

Daily Math Morning Work

Write the correct difference.

21 22 23 24 25 26 27 28 29 30

Philip has 25 eggs. He cooked 20 eggs.
How many eggs are left uncooked? _____

Count by 5's and fill in the missing numbers.

5 ___ 15 ___ 5 30

35 ___ ___ 50 ___ 60

Write the correct number.

three [ ] eight [ ]

Write the correct number word.

_____ 10 _____

_____ 7 _____

Identify if it is an odd or even number. Circle the correct word.

29	
odd	even

14	
odd	even

23	
odd	even

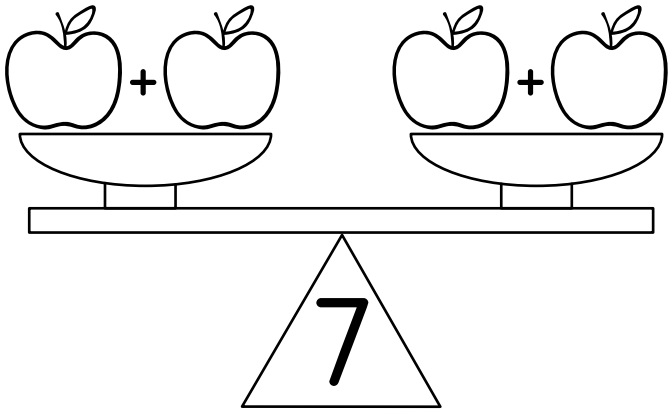

Look at the number on the box. Use the numbers to balance the scale.

4	3	5	2

Identify if the equation is true or false.

5+3=8	true	false
7+2=9	true	false
3+2=6	true	false
1+2=3	true	false

Name: _____

THANKSGIVING

DAY 6

Daily Math Morning Work

Count by 4's and fill in the missing numbers.

4 ☐ 16 ☐ 24 ☐ 32 ☐ 40

Write the missing numbers to make 10.

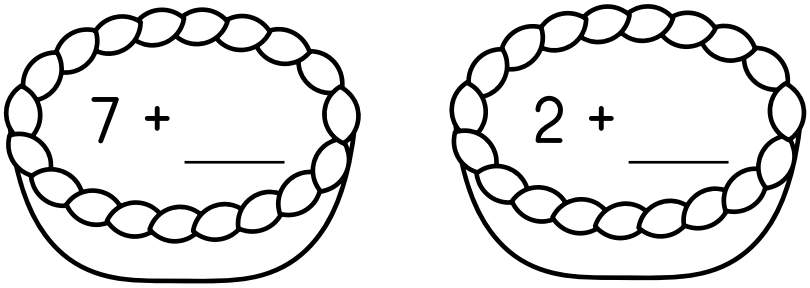

Draw the hands on the clock.

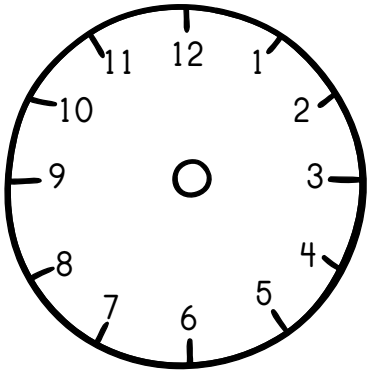

11:10

Color 1/2 of the pumpkin pie.

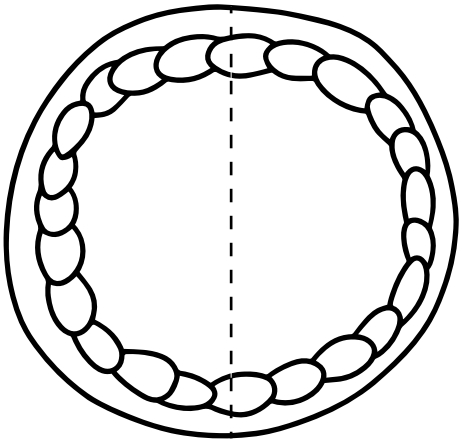

Color 1/4 of the pumpkin pie.

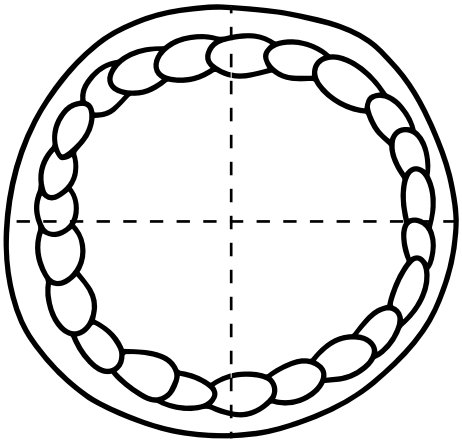

Color the image that is round.

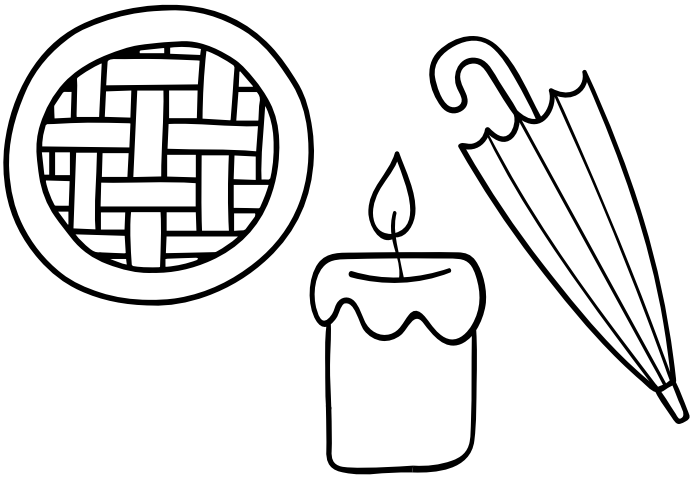

Circle the number of apples.

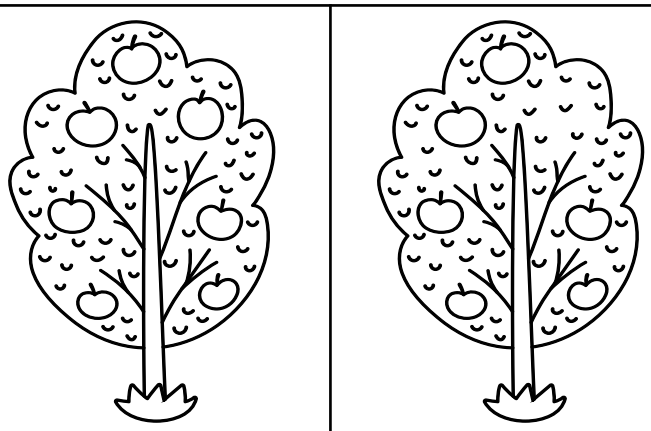

7	5	4	6

Name: _____

THANKSGIVING

DAY 7

Daily Math Morning Work

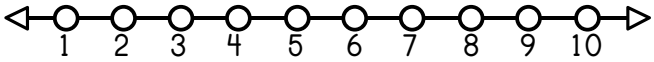

Write the correct difference.

There are ten birds on the branch. Two of the birds flew away.
How many birds are left? _____

Write the number sentence and solve the problem.

Tom ate three cupcakes. Then Tom ate five more.
How many cupcakes did Tom eat?

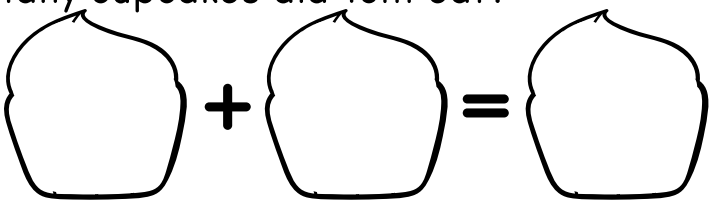

Fill in the missing numbers.

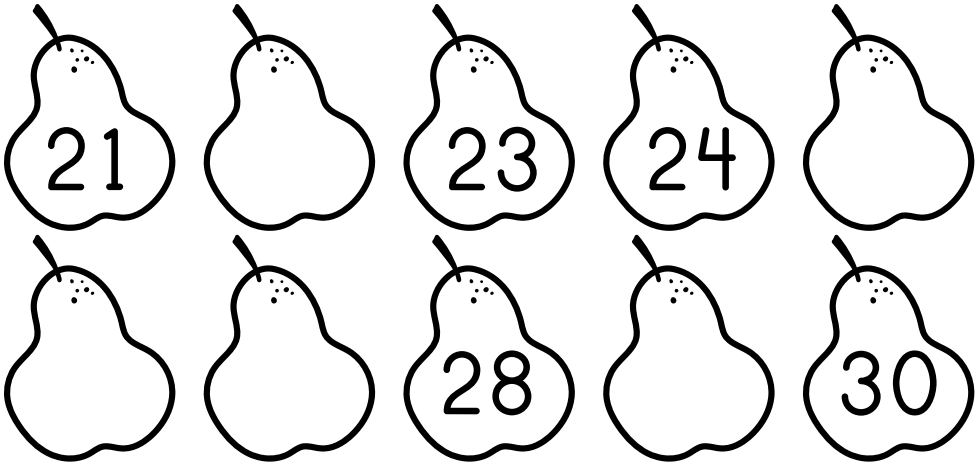

Color the difference.

11-2		
9	10	8

10-5		
4	5	6

9-7		
3	2	1

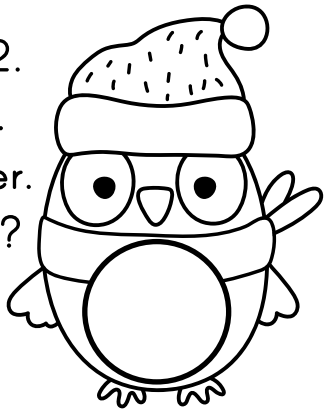

Write the correct number in the owl.

I am higher than 12.
I am lower than 14.
I am an odd number.
What number am I?

I am thinking of a number it has five ones and two tens.
What number am I?

tens	ones