Build a Heart

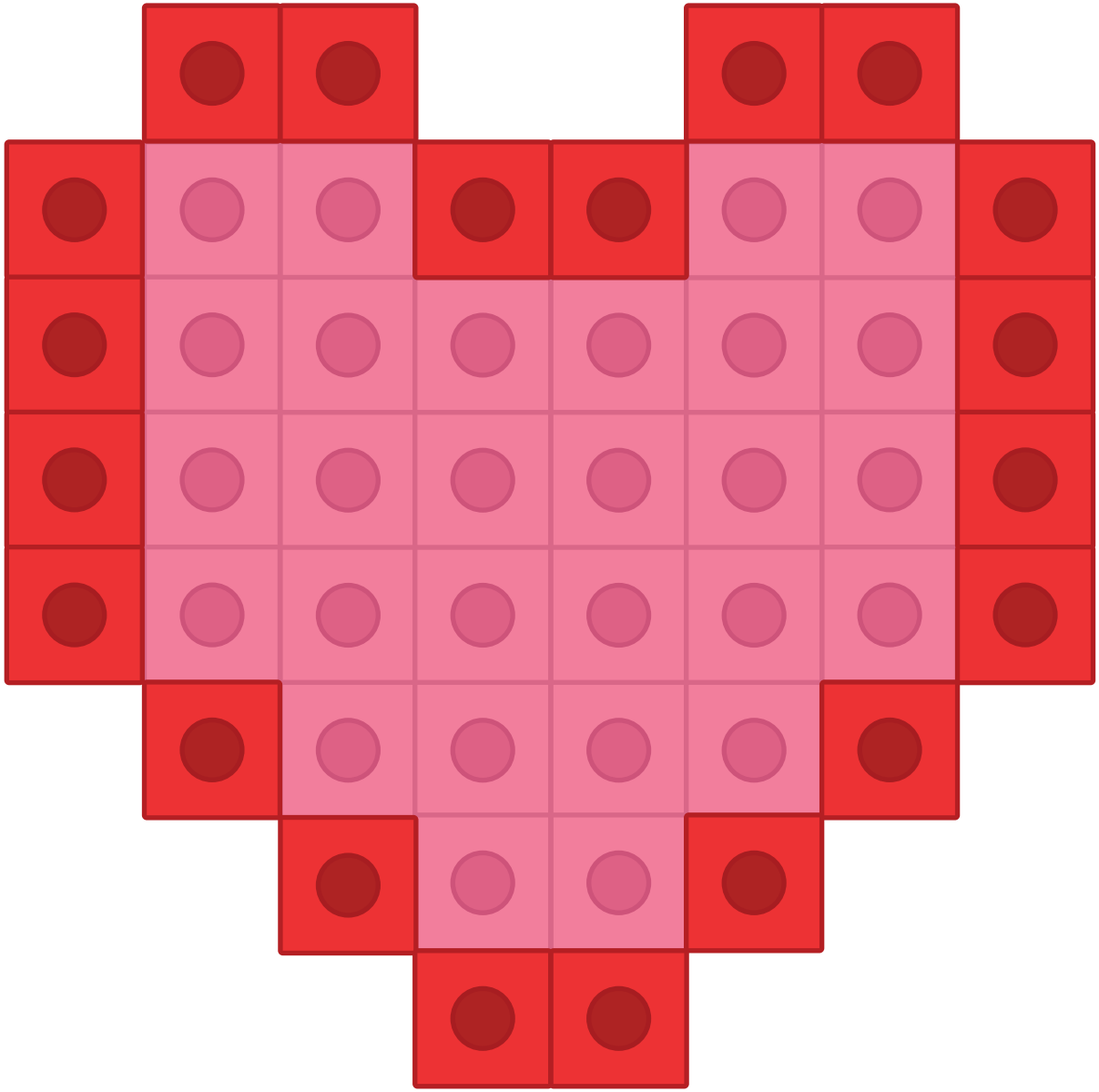

Instructions: Use Snap Cubes to create a Heart.

Number of Cubes used:

What is 1 more than that number?

What is 1 less than that number?

What is 1 less than that number?

How many pink snap cubes did you use?

Build a Tulip

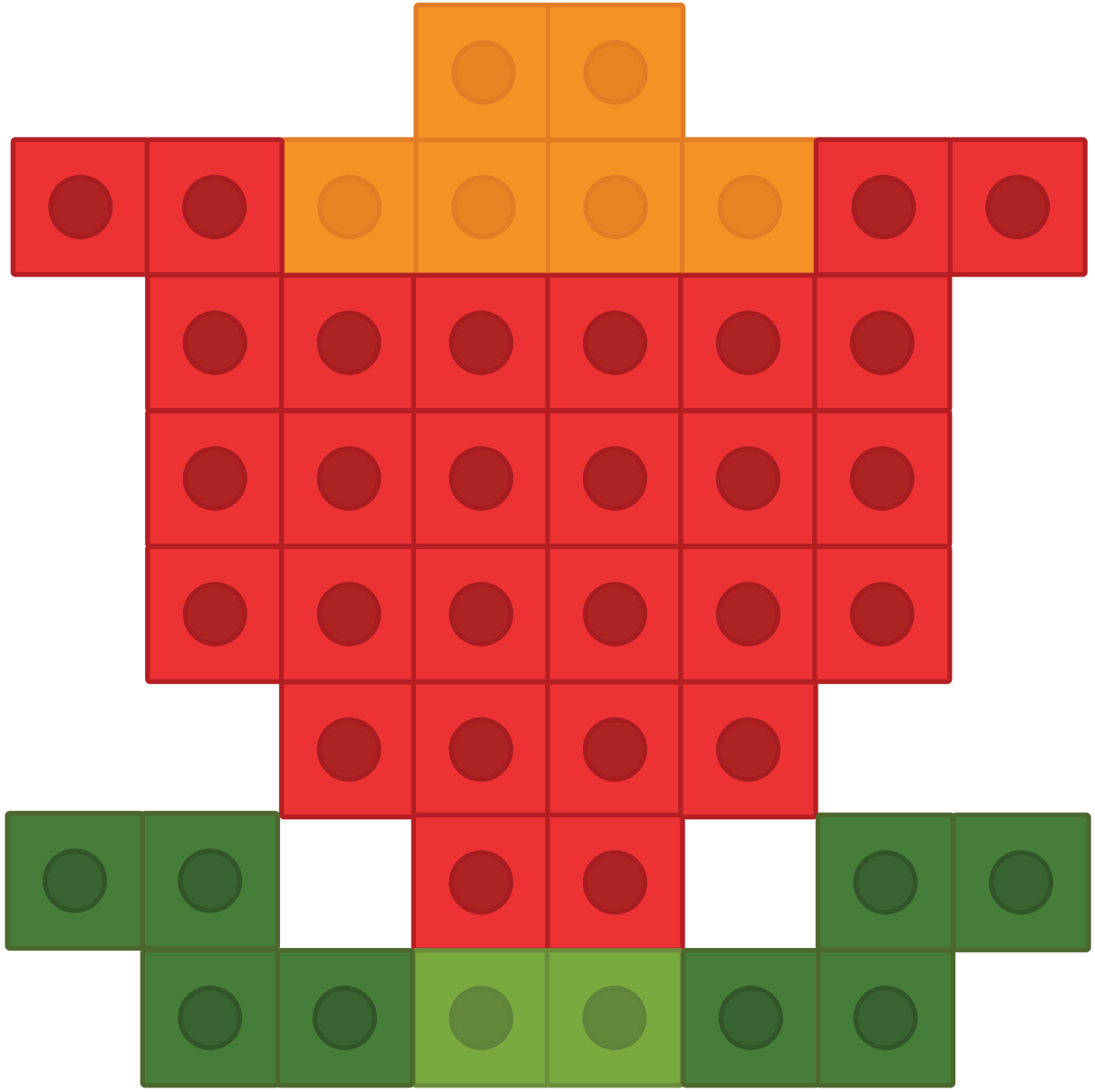

Instructions: Use Snap Cubes to create a Tulip.

Number of Cubes used:

What is 1 more than that number?

What is 1 less than that number?

What is 1 less than that number?

How many orange snap cubes did you use?

Build a Cupcake

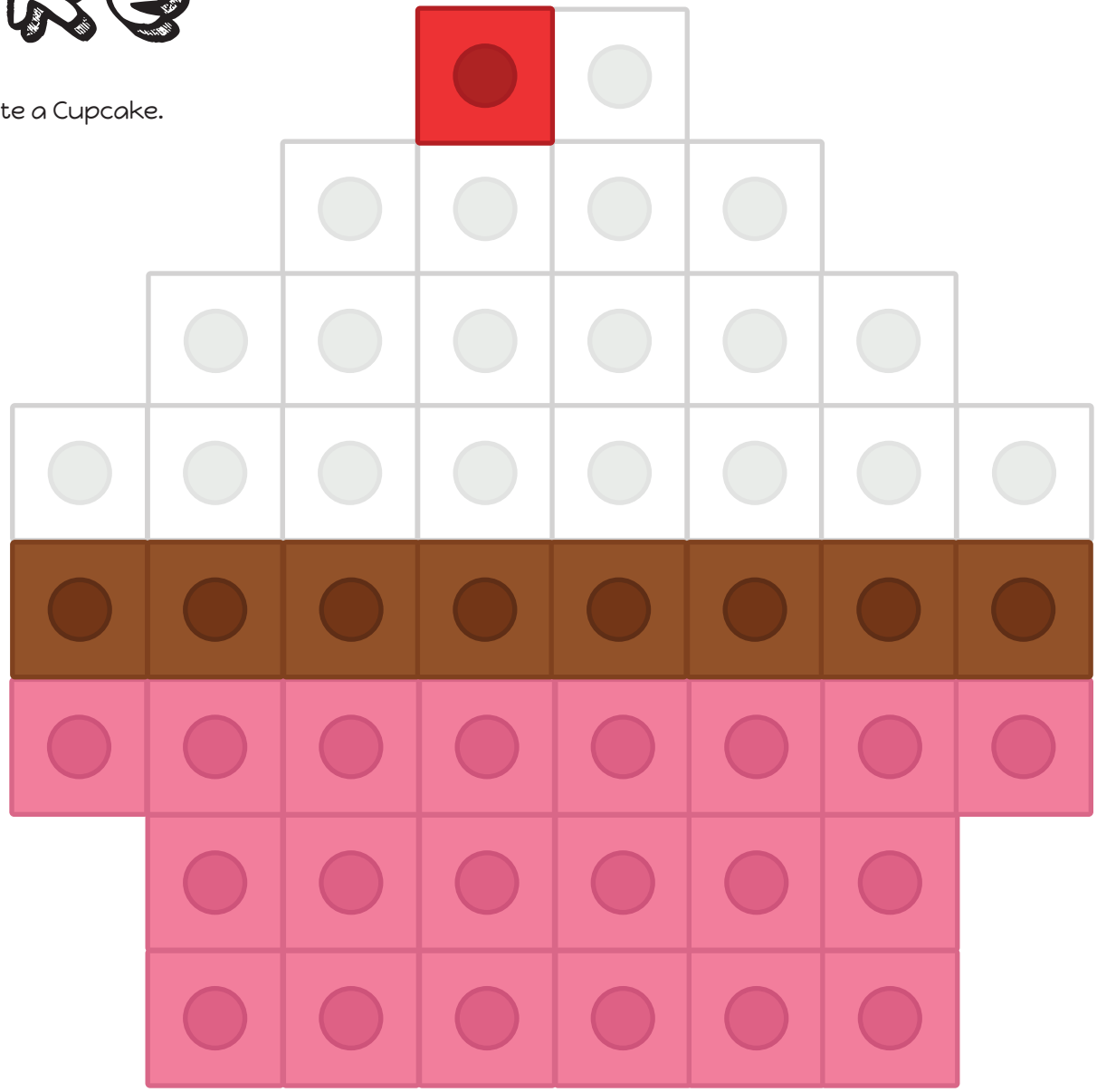

Instructions: Use Snap Cubes to create a Cupcake.

Number of Cubes used:

What is 1 more than that number?

What is 1 less than that number?

What is 1 less than that number?

How many red snap cubes did you use?

Build a Lip

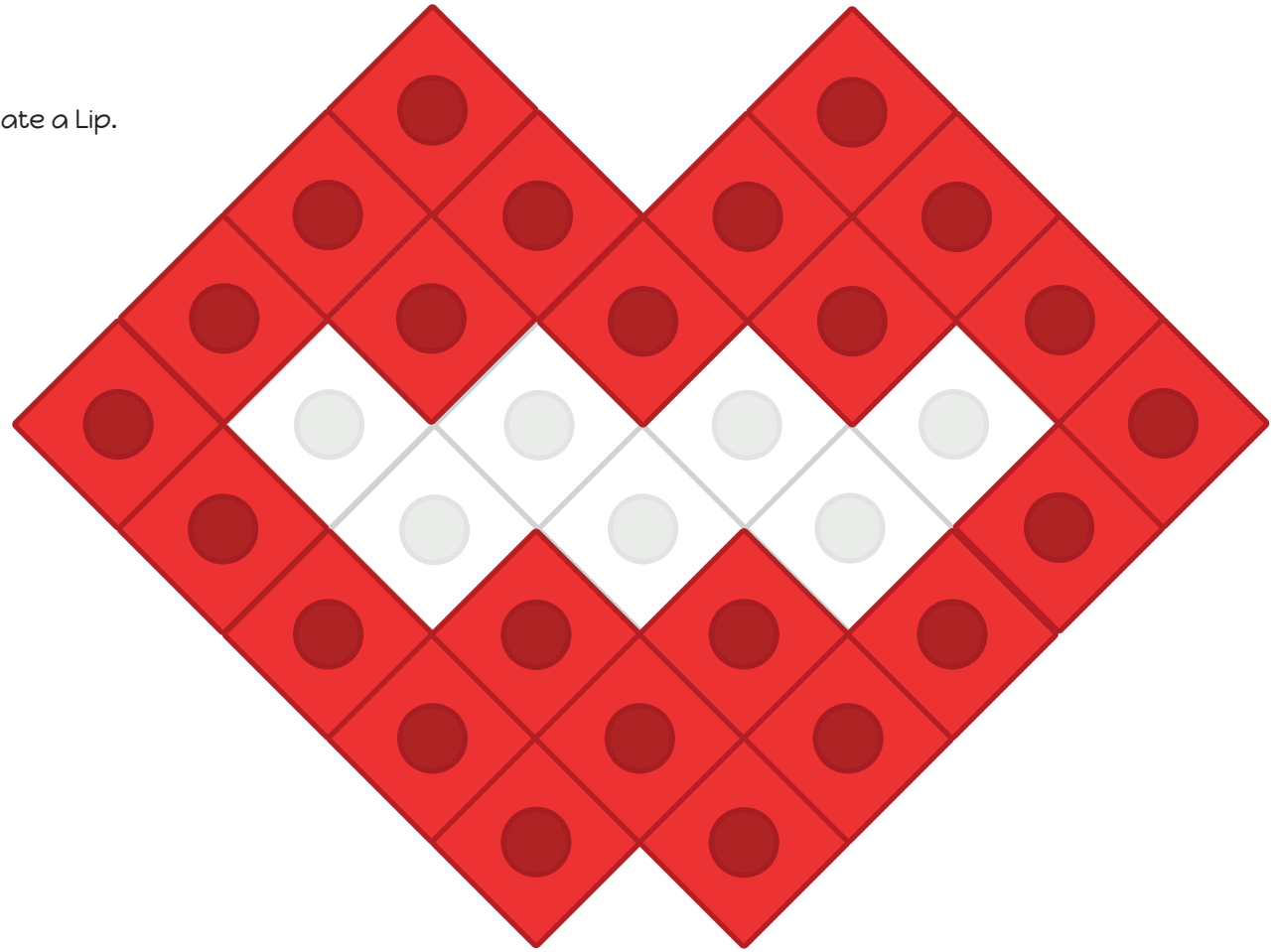

Instructions: Use Snap Cubes to create a Lip.

Number of Cubes used:

What is 1 more than that number?

What is 1 less than that number?

What is 1 less than that number?

How many red snap cubes did you use?

Build an Envelope

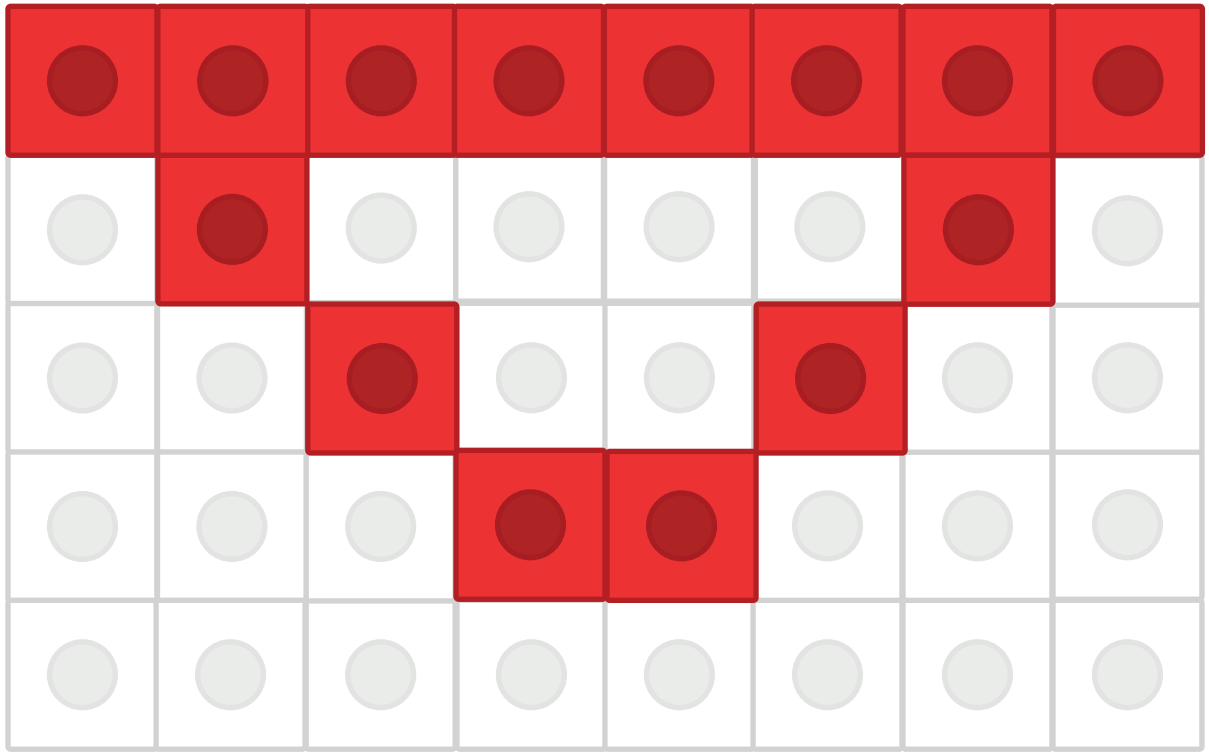

Instructions: Use Snap Cubes to create a Elevelope.

Number of Cubes used:

What is 1 more than that number?

What is 1 less than that number?

What is 1 less than that number?

How many white cubes did you use?

Build a Rose

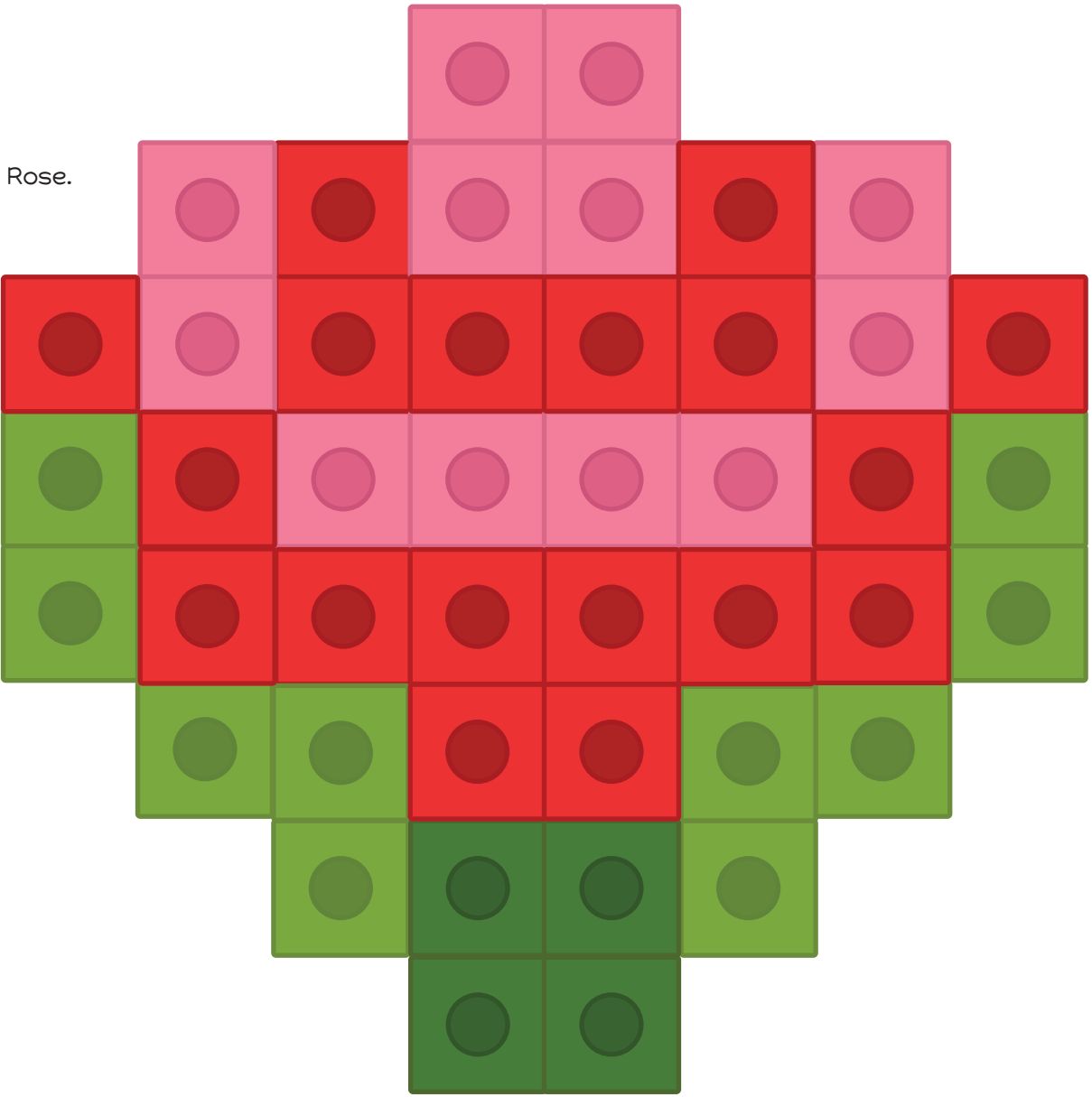

Instructions: Use Snap Cubes to create a Rose.

Number of Cubes used:

What is 1 more than that number?

What is 1 less than that number?

What is 1 less than that number?

How many red snap cubes did you use?

Build a Cookie

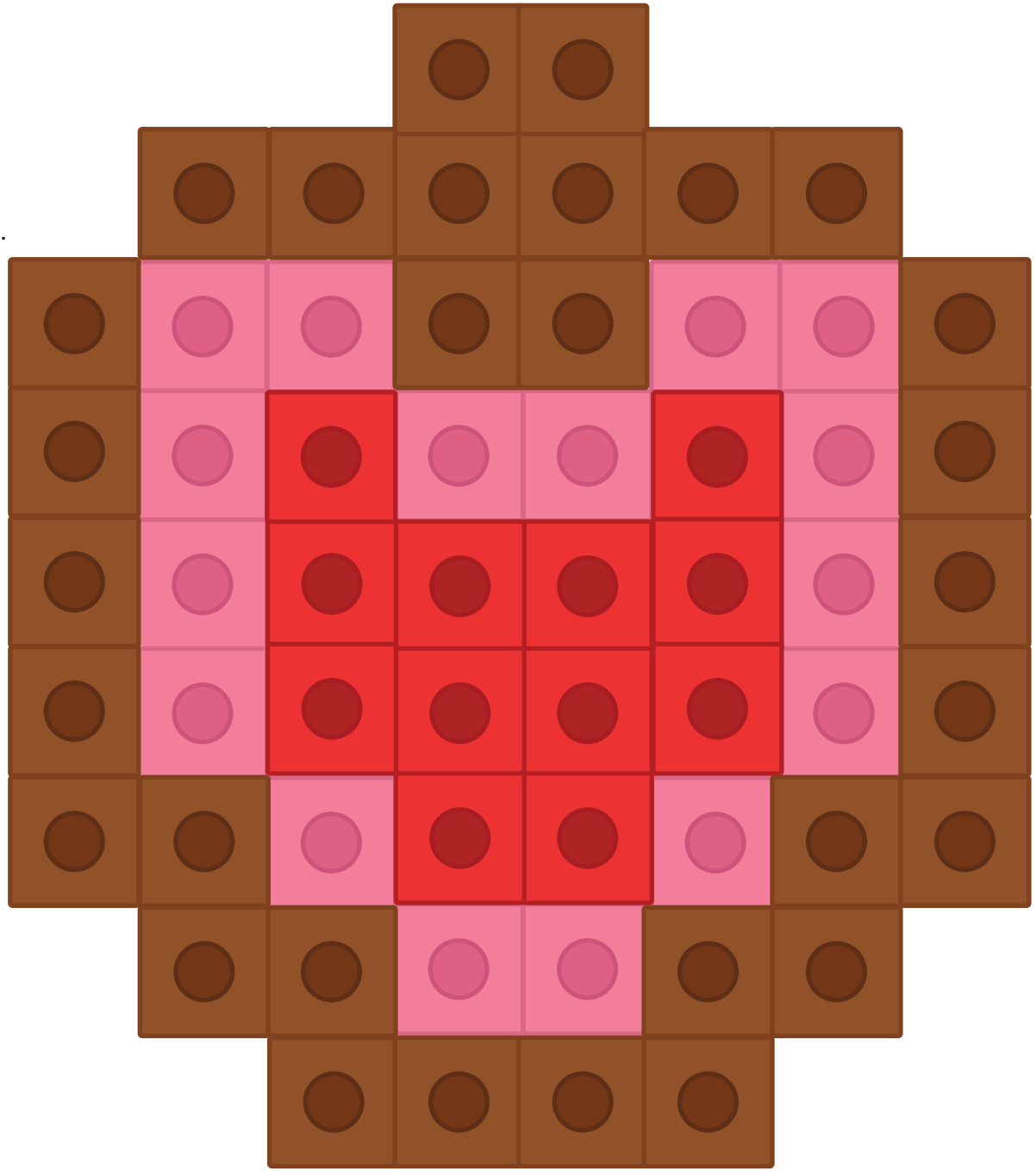

Instructions: Use Snap Cubes to create a Cookie.

Number of Cubes used:

What is 1 more than that number?

What is 1 less than that number?

What is 1 less than that number?

How many brown snap cubes did you use?

Build a Strawberry

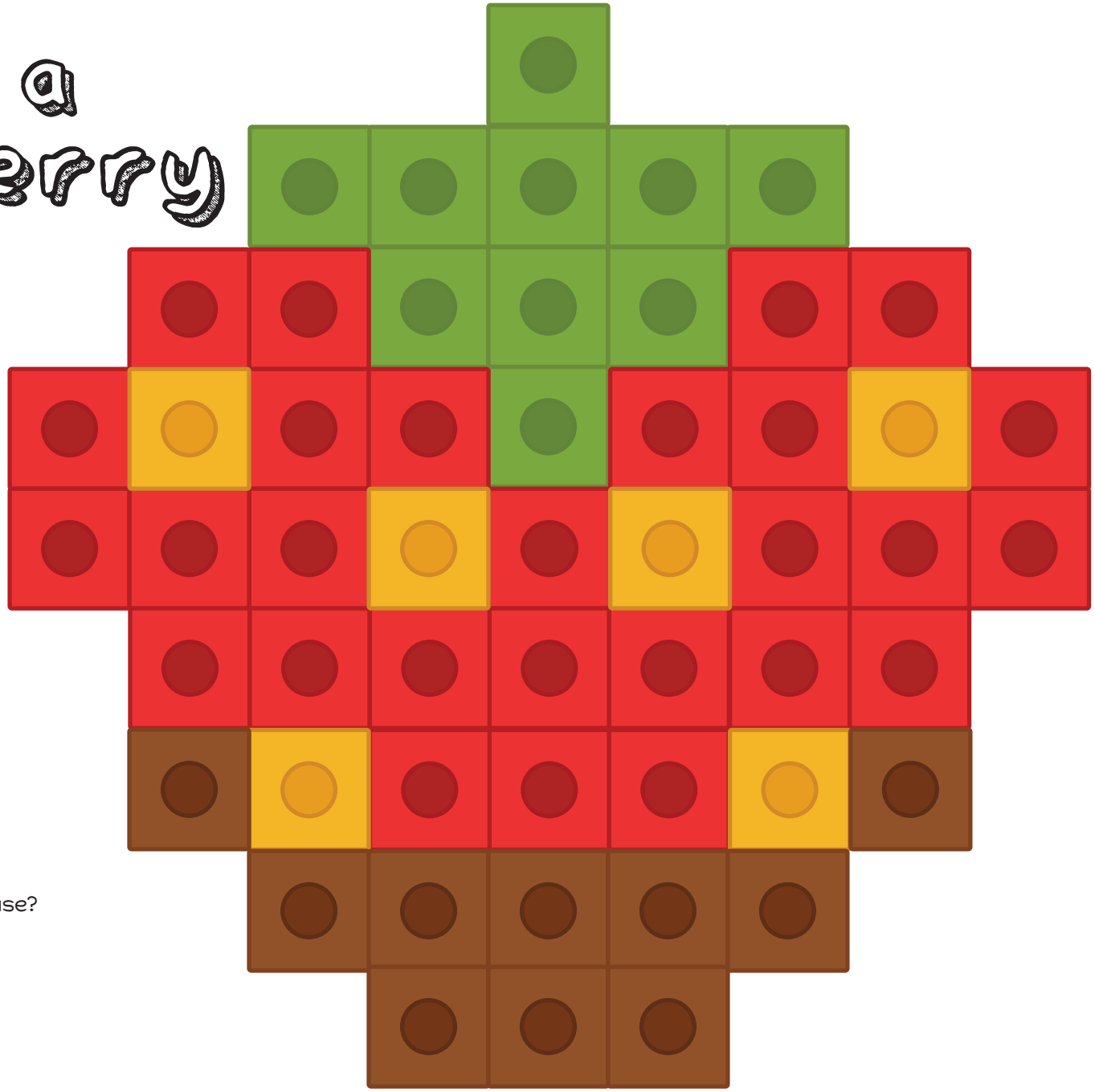

Number of Cubes used:

What is 1 more than that number?

What is 1 less than that number?

What is 1 less than that number?

How many green snap cubes did you use?

Build a Chocolate bar

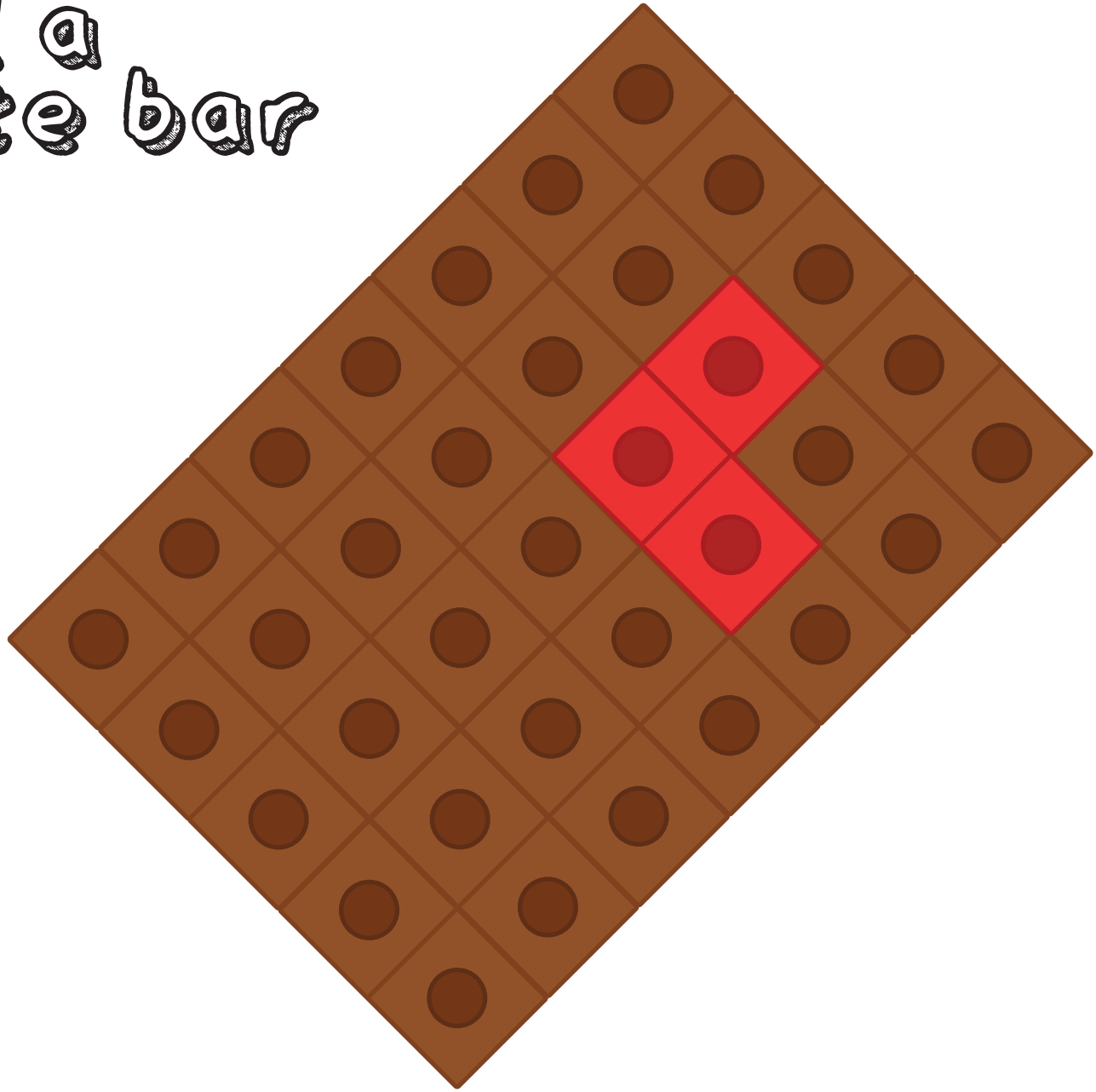

Number of Cubes used:

What is 1 more than that number?

What is 1 less than that number?

What is 1 less than that number?

How many red snap cubes did you use?